# Making shapes

1. A builder is making a patio out of 5 square concrete slabs.

   What shapes could he make?

   Draw five different shapes in the space below.

2. Draw two different rectilinear shapes each with an area of 6 squares.

**3**

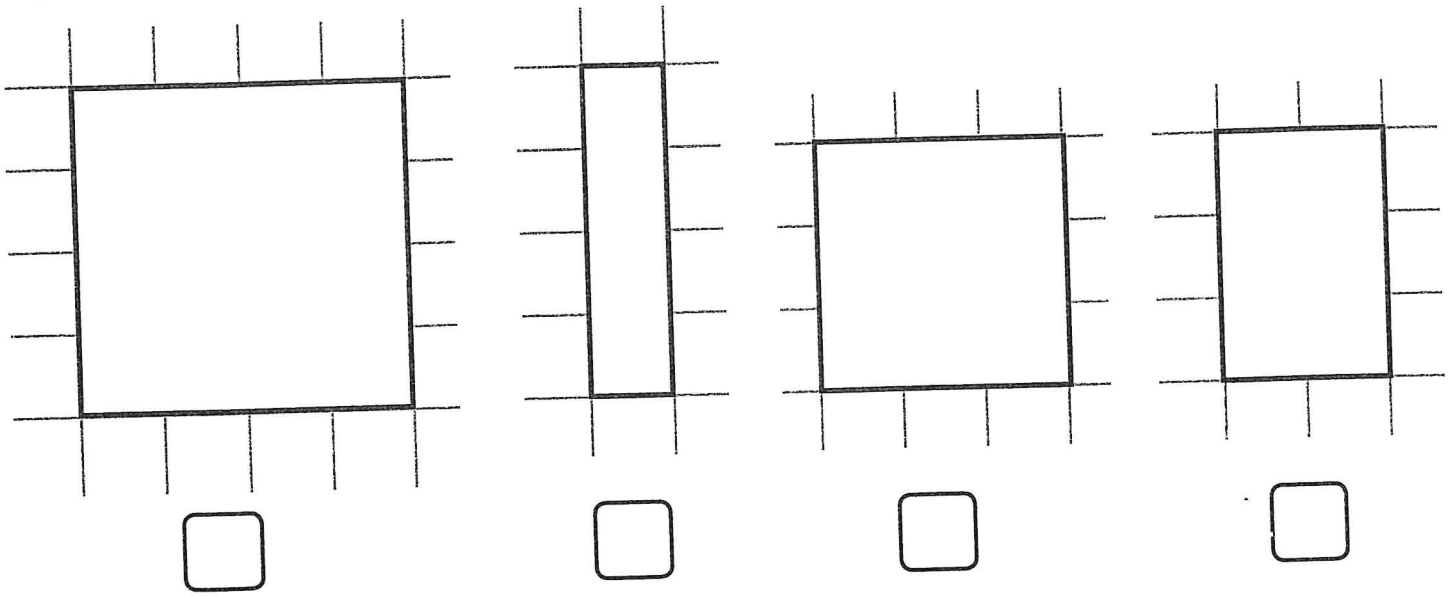

Tick the patios that can be made using 4 square concrete slabs.

**4**

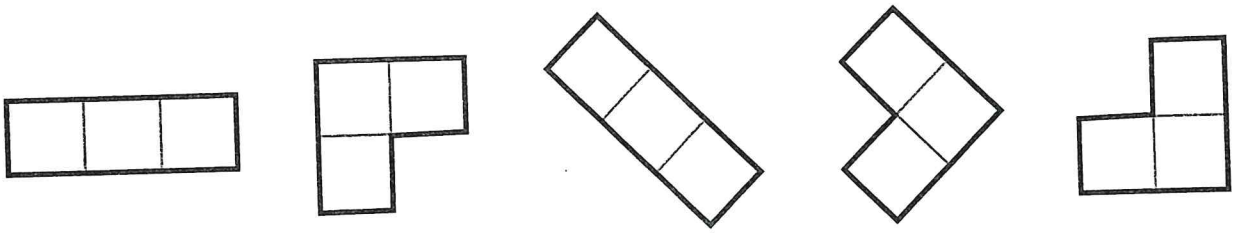

Class 4 have been asked to make as many different shapes as possible using 3 squares.

They draw the following shapes.

**a)** What mistake have they made?

_____

_____

**b)** How can they make sure they do not make this mistake again?

_____

_____

**5** Write your first name using squares then answer the questions below.

CHALLENGE

a) Write down the area of each letter underneath it.

b) Which letter has the largest area? Letter ☐

c) What is the total area of your name? ☐ squares

## Reflect

Kyle is learning how to make different rectilinear shapes out of the same number of squares.

Write three rules to help him to know what to do.

1. _____

2. _____

3. _____