Comparing area

1

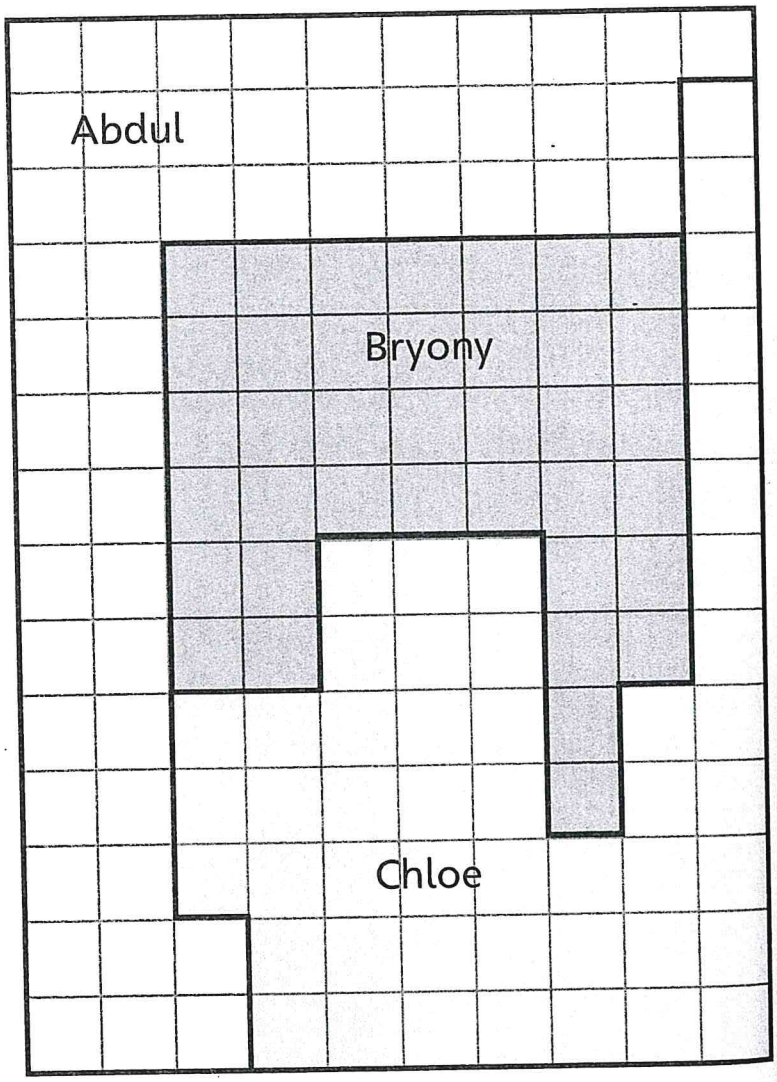

Abdul, Bryony and Chloe have finished playing a game.

The winner is the person who has made the shape with the largest area.

a) Without counting, who do you think has won the game?

_____

b) Now count the squares to complete the table.

Player	Area of shape
Abdul	
Bryony	
Chloe	

c) Who has won the game? Explain how you know.

_____

_____

2

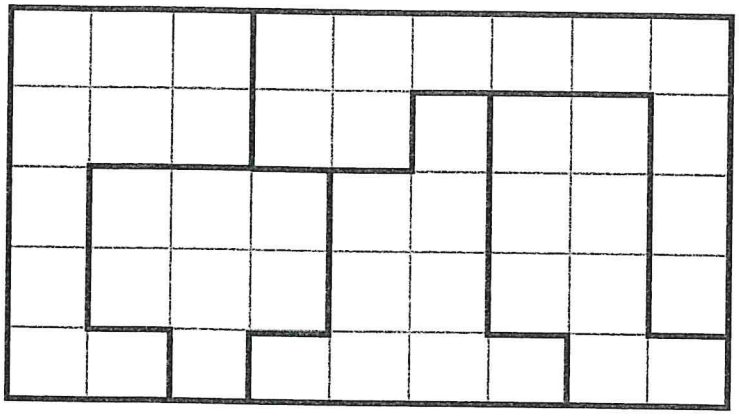

Look carefully at the shapes on this board.

a) Label the shape with the smallest area A.

b) Label the shape with the greatest area B.

c) The area of the whole board is ☐ squares.

3

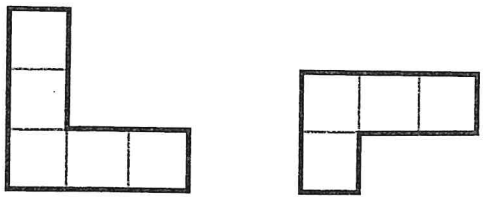

Write the area of each shape in the box underneath, then colour in the shape with the larger area in each pair.

a)

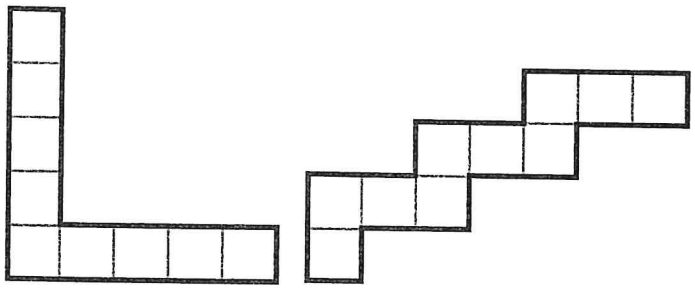

☐ squares ☐ squares

c)

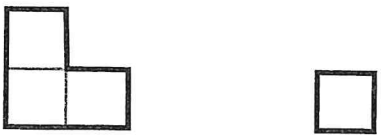

☐ squares ☐ squares

b)

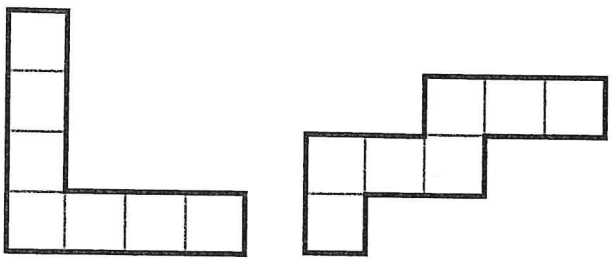

☐ squares ☐ square

d) ☐ squares ☐ squares

CHALLENGE

4

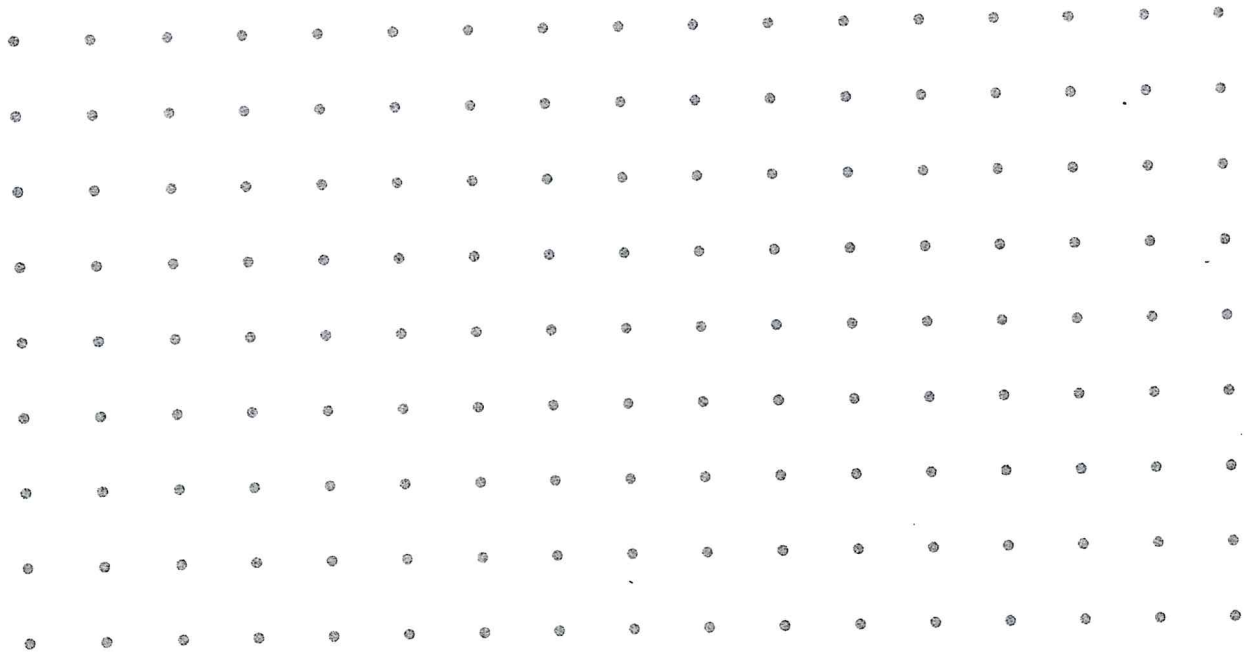

Is it always, sometimes or never true that taller, wider shapes have a greater area than shorter, narrower shapes?

_____

_____

Draw some shapes to try out your ideas.

Reflect

To compare the areas of two shapes, I would _____

_____

_____

_____